Name_____ HR_____ K.4

Number Sense/Fluency

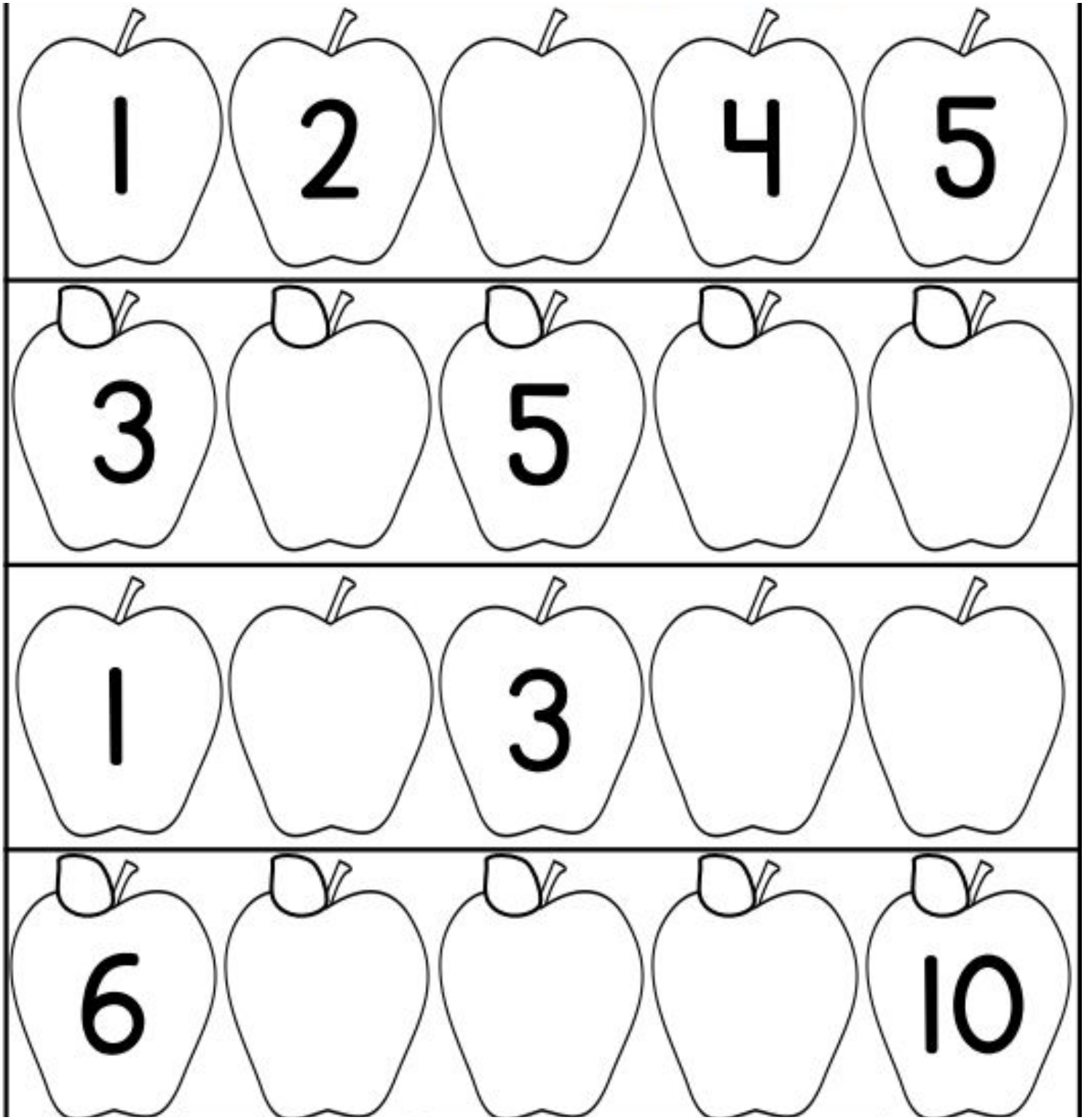

Complete each row of apples.

Keep going →

Problem Solving

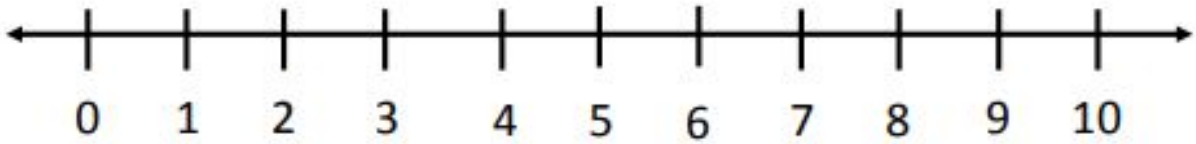

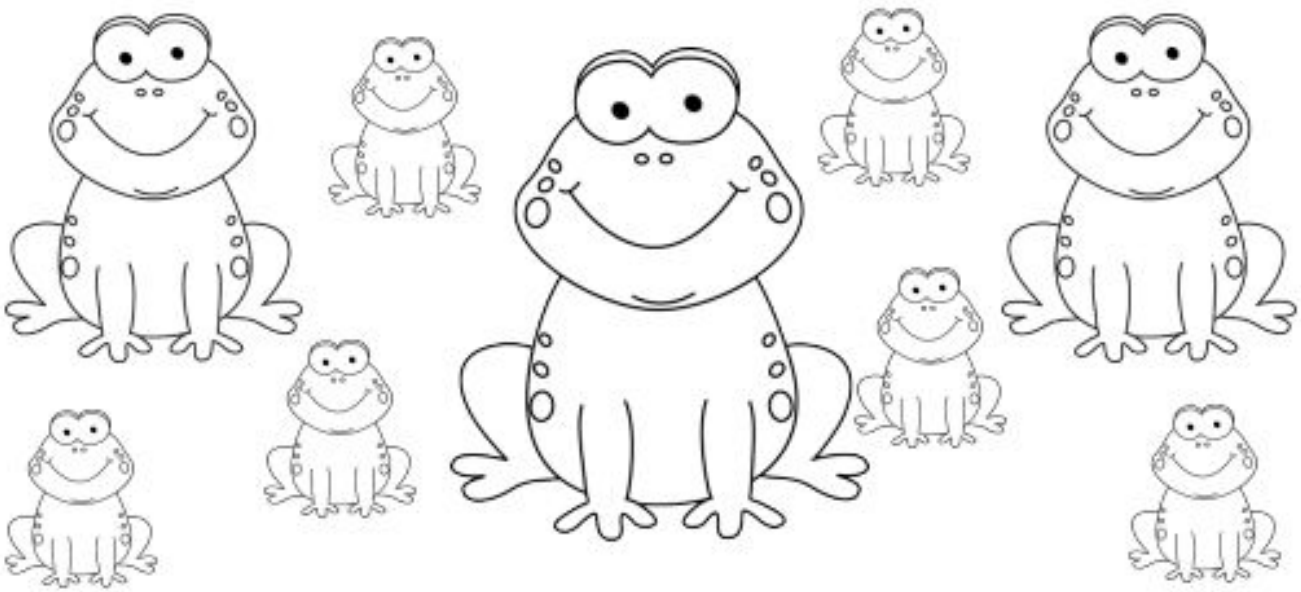

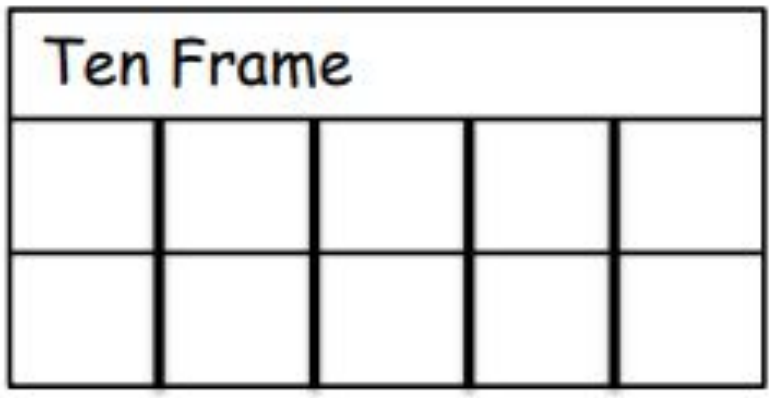

Charlie likes to catch frogs. He caught 3 BIG frogs and 6 little frogs. How many frogs did he catch in all?

Charlie caught _____ frogs.